Recorder Note Identification Practice

Name:_____

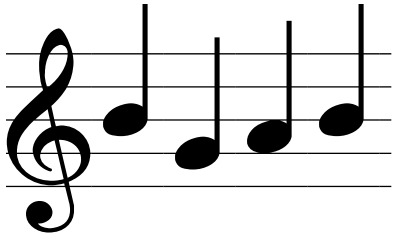

Level 1. Identify these notes on the treble staff.

1. ___ ___ ___

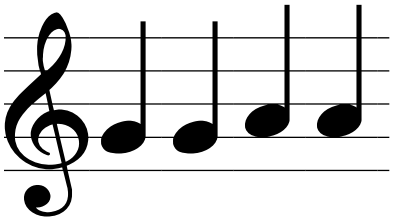

2. ___ ___ ___ ___

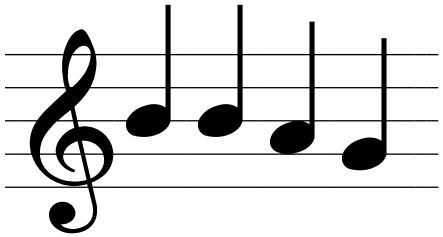

3. ___ ___ ___ ___

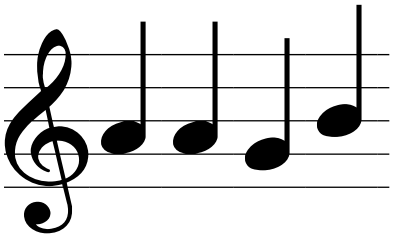

4. ___ ___ ___ ___

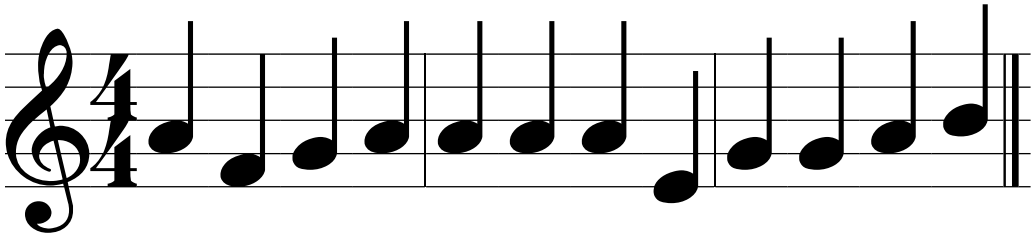

Level 2. Identify the notes in measure 2.

1.

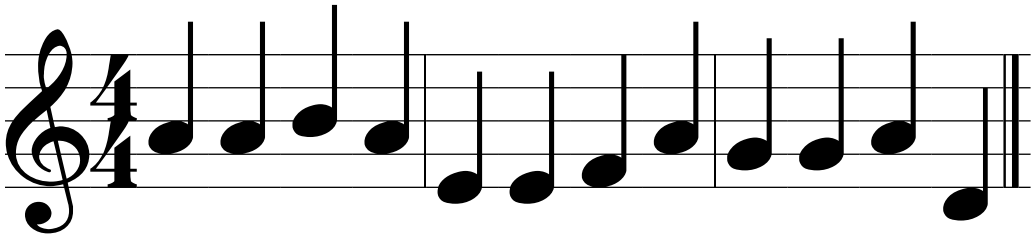

2.

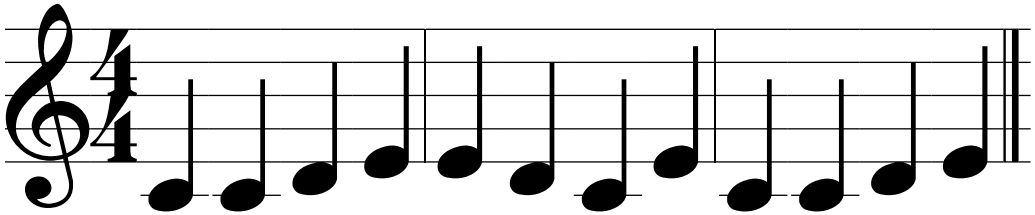

3.

Compose Please!

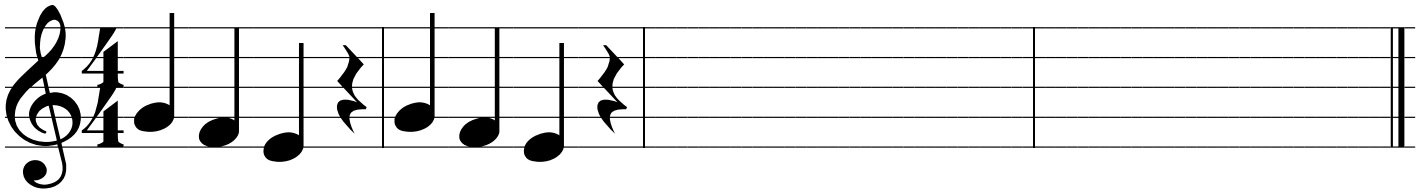

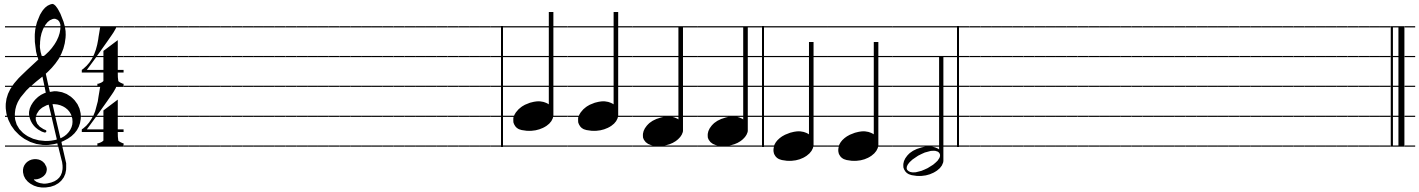

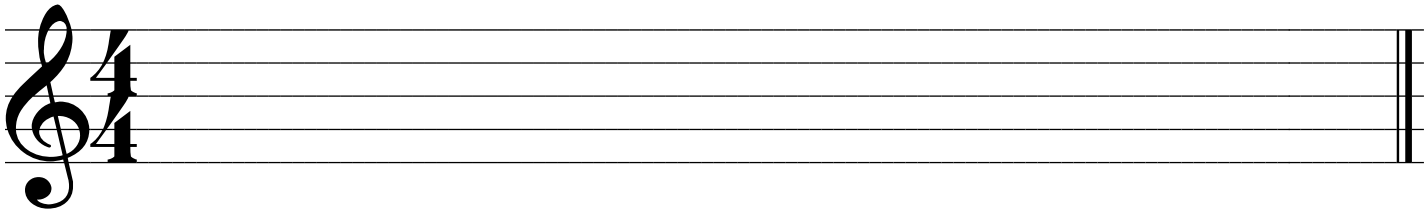

Hello musician! Below are three compositions that have been started, but not finished! The first one has the letter names below, but no notes on the staff. The second has notes but needs two more measures filled in. The final piece is for you to compose your own piece of work in 4/4 time signature. Please make sure all notes are labeled. Then practice your piece on your recorder